Roll that dice!

Take turns with your partner to roll the dice 25 times each.
Record each roll on the tally chart below.

Number Rolled	Tally	Total
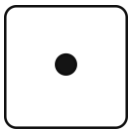		
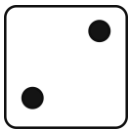		
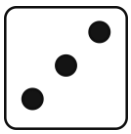		
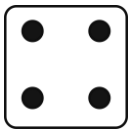		
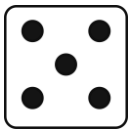		
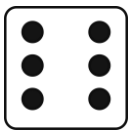		

1. Which number was rolled the most? _____. How many times? _____

2. Which number was rolled the least? _____. How many times? _____

Using the tally chart, create 3 of your own questions for your partner to solve.

1. _____

2. _____

3. _____

© Primary Stars Education